Multiply by drawing an array

Grade 3 Multiplication Worksheet

For each multiplication equation, draw a table of boxes and solve the equation.

3 x 2 = __

5 x 2 = __

4 x 3 = __

2 x 5 = __

Multiply by drawing an array

Grade 3 Multiplication Worksheet

For each multiplication equation, draw a table of boxes and solve the equation.

3 x 2 = 6

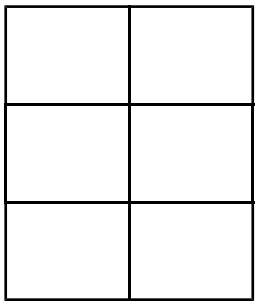

5 x 2 = 10

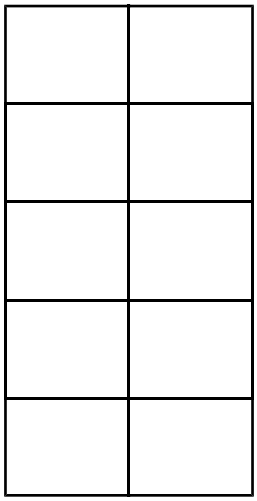

4 x 3 = 12

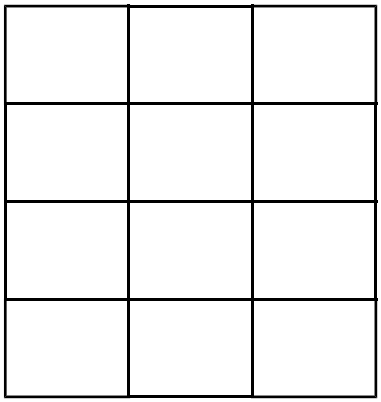

2 x 5 = 10

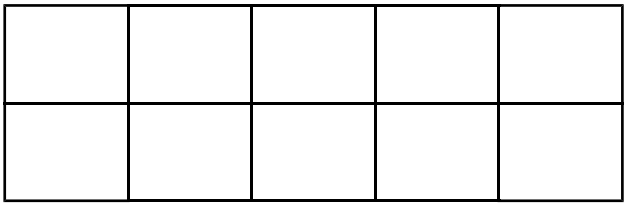